2014 HIGHER SCHOOL CERTIFICATE EXAMINATION

Mathematics General 2

Section II

75 marks
Attempt Questions 26–30
Allow about 1 hour and 55 minutes for this section

Answer the questions in the spaces provided.

Your responses should include relevant mathematical reasoning and/or calculations.

Extra writing space is provided on pages 33 and 34. If you use this space, clearly indicate which question you are answering.

Please turn over

Office Use Only – Do NOT write anything, or make any marks below this line.

Question 26 (15 marks)

(a) Expand $4x\left(7x^4 - x^2\right)$. **1**

$28x^4 - 4x^2$

(b)

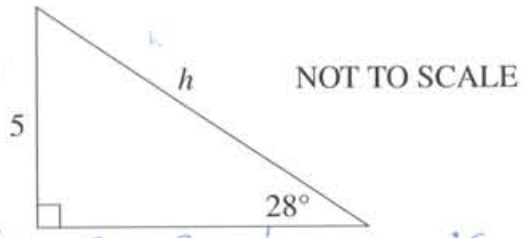

Calculate the value of h correct to two decimal places. **2**

$c^2 = a^2 + b^2 - 2ab\cos C$

$c^2 =$

$h = 5 \times \tan 28$

$h = 2.66$

$\therefore h = 2.66$

(c) Solve the equation $\dfrac{5x+1}{3} - 4 = 5 - 7x$. **3**

$\dfrac{5x+1}{3} - 4 = 5 - 7x$ $\quad \dfrac{6x}{3} - 4 = 5 - 7x$

$\dfrac{5x+1}{3} = 9 - 7x$ $\quad \dfrac{6x}{3} = 9 - 7x$

$5x + 1 = 3 - 7x$

$\dfrac{5x}{5} = \dfrac{2 - 7x}{5}$ $\quad x =$

Question 26 continues on page 15

Office Use Only – Do NOT write anything, or make any marks below this line.

Question 26 (continued)

(d) Solve these simultaneous equations to find the values of x and y. **3**

$$y = 2x + 1$$
$$x - 2y - 4 = 0$$

① $y = 2x + 1$

② $x - 2y - 4 = 0$

sub ① into ②

$\frac{-4y}{2} - 2y - 4 = 0$

$-4 \quad \frac{-4y}{2} - 2y = 0$

$y = 2x + 1$

$\frac{-4y}{2} = \frac{2x}{2}$

$x = \frac{-4y}{2}$

$-4y = 2x$

$y = 1x$

(e)

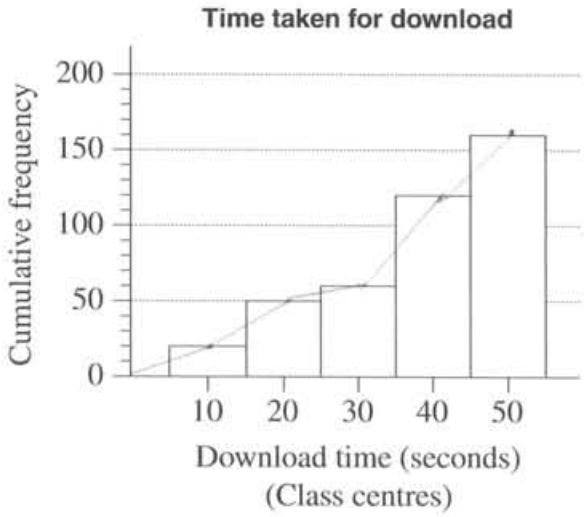

The times taken for 160 music downloads were recorded, grouped into classes and then displayed using the cumulative frequency histogram shown. **2**

On the diagram, draw the lines that are needed to find the median download time.

Question 26 continues on page 16

Office Use Only – Do NOT write anything, or make any marks below this line.

Question 26 (continued)

(f) The weight of an object on the moon varies directly with its weight on Earth. An astronaut who weighs 84 kg on Earth weighs only 14 kg on the moon. **2**

A lunar landing craft weighs 2449 kg when on the moon. Calculate the weight of this landing craft when on Earth.

84 ÷ 14 = 6

∴ 6 times the weight

2449 × 6 = 14694 kg

∴ on Earth = 14 694 kg

Question 26 continues on page 17

Office Use Only – Do NOT write anything, or make any marks below this line.

DO NOT write in this area.

Question 26 (continued)

(g) Singapore is located at 1°N 104°E and Sydney is located at 34°S 151°E. **2**

What is the time difference between Singapore and Sydney? (Ignore daylight saving.)

.....

.....

.....

.....

.....

.....

.....

End of Question 26

Please turn over

Office Use Only – Do NOT write anything, or make any marks below this line.

Question 27 (15 marks)

(a) Alex is buying a used car which has a sale price of $13 380. In addition to the sale price there are the following costs:

Transfer of registration	$30
Stamp Duty	401.40

(i) Stamp Duty for this car is calculated at $3 for every $100, or part thereof, of the sale price. **1**

Calculate the Stamp Duty payable.

13 380 ÷ 100 × 3 = 401.40

∴ stamp Duty = $401.40

(ii) Alex borrows the total amount to be paid for the car including Stamp Duty and transfer of registration. Interest on the loan is charged at a flat rate of 7.5% per annum. The loan is to be repaid in equal monthly instalments over 3 years. **4**

Calculate Alex's monthly repayments.

I = Prn P = 13811.40

r = 7.5

n = 12 × 3

13811.40 × 0.075 × $\frac{12}{3}$

∴ $4143.42

Question 27 continues on page 19

Office Use Only – Do NOT write anything, or make any marks below this line.

DO NOT write in this area.

Question 27 (continued)

(iii) Alex wishes to take out comprehensive insurance for the car for 12 months. The cost of comprehensive insurance is calculated using the following: **3**

Base rate	\$845
Fire Service Levy (FSL)	1% of base rate
Stamp Duty	5.5% of the total of base rate and FSL
GST	10% of the total of base rate and FSL.

Find the total amount that Alex will need to pay for comprehensive insurance.

845 + FS = $\frac{1}{100}$ × 845 = \$8.45

SD = $\frac{5.5}{100}$ × 845 + 8.45

= \$54.925

GST = $\frac{10}{100}$ × 845 + 8.45

= \$92.95

∴ = 8.45 + 54.925 + 92.95

= \$1080.40

∴ Total = \$1080.40

(iv) Alex has decided he will take out the comprehensive car insurance rather than the less expensive non-compulsory third-party car insurance. **1**

What extra cover is provided by the comprehensive car insurance?

It provides full cover for anyone other than owner in an accident and covers costs if you hit someone for their damage

Question 27 continues on page 20

Office Use Only – Do NOT write anything, or make any marks below this line.

Question 27 (continued)

(b) Xuso is comparing the costs of two different ways of travelling to university. **2**

Xuso's motorcycle uses one litre of fuel for every 17 km travelled. The cost of fuel is \$1.67/L and the distance from her home to the university car park is 34 km. The cost of travelling by bus is \$36.40 for 10 single trips.

Which way of travelling is cheaper and by how much? Support your answer with calculations.

34 ÷ 17 = 2

2 × 1.67/L = 3.34

3.34 × 10 = 33.40

∴ 10 trips = \$33.40 on motorcycle

36.40 − 33.40 = \$3 ∴ motorcycle is \$3.00 cheaper.

(c)

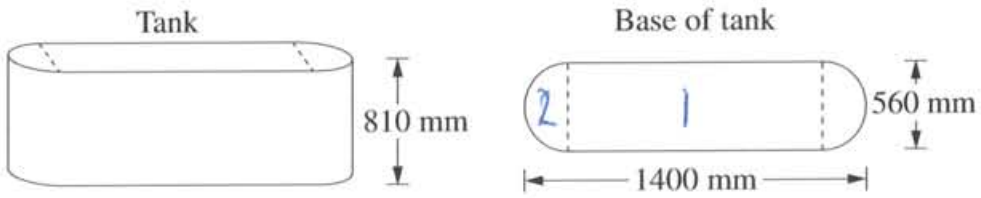

The base of a water tank is in the shape of a rectangle with a semicircle at each end, as shown. **4**

The tank is 1400 mm long, 560 mm wide, and has a height of 810 mm.

NOT TO SCALE

What is the capacity of the tank, to the nearest litre?

V = Ah

1. V = 1400 × 560 × 810

= 635.04L

2 V = Ah

V = π 5.6² × 8.1

= 798.01

∴ V = 635.04 + 798.01 = 1434.05

∴ 14.34 L

End of Question 27

Office Use Only – Do NOT write anything, or make any marks below this line.

Do NOT write in this area.

Question 28 (15 marks)

(a)

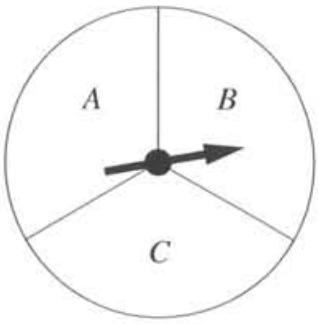

James plays a game involving a spinner with sectors of equal size labelled A, B and C, as shown. **2**

He pays \$2 to play the game. He wins \$5 if the spinner stops in A and 50 cents if it stops in B or C.

Calculate James's financial expectation for the game.

1. -\$2.00 + 50c = -\$1.50 loss
2. -\$2.00 + 50c = -\$1.50 loss
3. -\$2.00 + 5.00 = \$3.00 win

$\frac{1}{3}$ chance of winning.

Question 28 continues on page 22

Office Use Only – Do NOT write anything, or make any marks below this line.

Question 28 (continued)

(b)

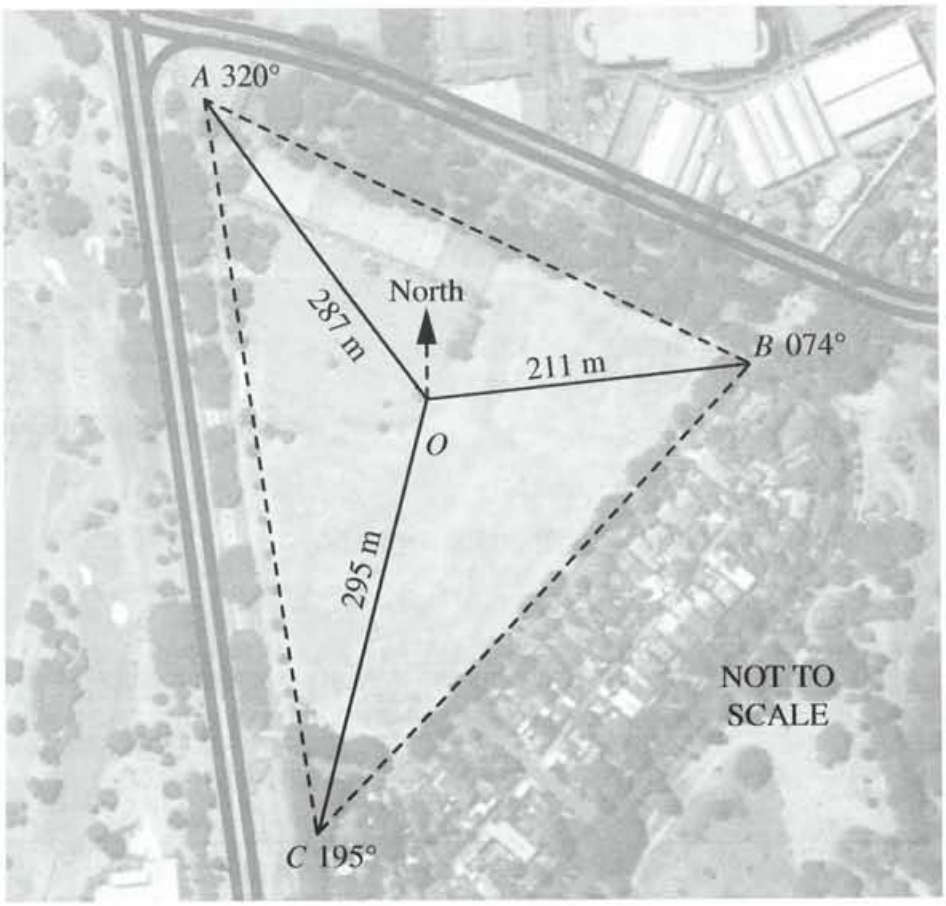

A radial compass survey of a sports centre is shown in the diagram.

(i) Show that the size of angle AOB is 114°. **1**

$\cos C = \frac{a^2+b^2}{}$ $c^2 = a^2+b^2-2ab\cos C$

$c^2 = 211^2+287^2-2\times 211\times 287\times \cos 74$

$= 305°$

Question 28 continues on page 23

Office Use Only – Do NOT write anything, or make any marks below this line.

Do NOT write in this area.

Question 28 (continued)

(ii) Calculate the length of the boundary AB, to the nearest metre. **2**

$C^2 = a^2 + b^2 - 2ab\cos C$

$C^2 = \sqrt{211^2 + 287^2 - 2 \times 211 \times 287 \times \cos 74}$

$\therefore AB = 305\text{m}$

(iii) Find the area of triangle AOB in hectares, correct to two significant figures. **3**

$A = \frac{1}{2}ab\sin C$

$A = \frac{1}{2} 211 \times 287 \times \sin 114$

$A = 27660.79$

$\therefore = 2.79$ hectares

(c)

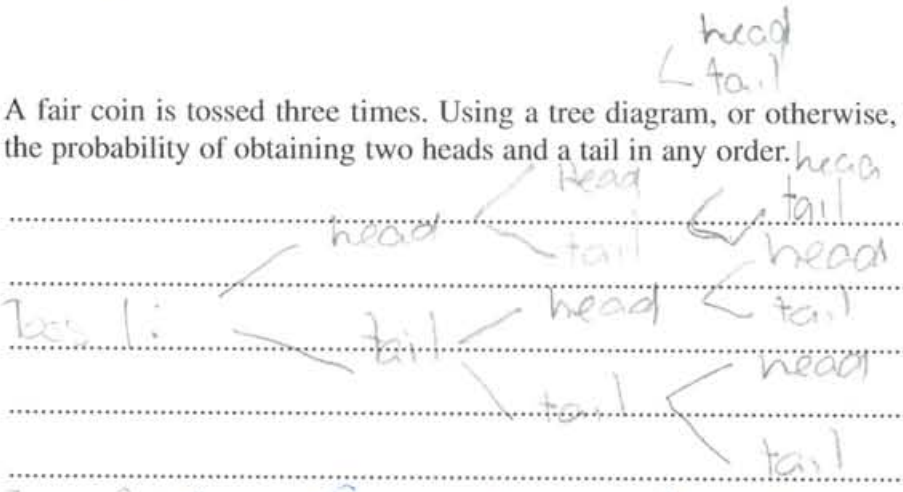

A fair coin is tossed three times. Using a tree diagram, or otherwise, calculate the probability of obtaining two heads and a tail in any order. **2**

Toss 1:

Toss 2: $\therefore = \frac{2}{6}$ $\therefore = \frac{1}{3}$ chance of obtaining 2 heads and a tail

Toss 3:

Question 28 continues on page 24

Office Use Only – Do NOT write anything, or make any marks below this line.

Question 28 (continued)

(d)

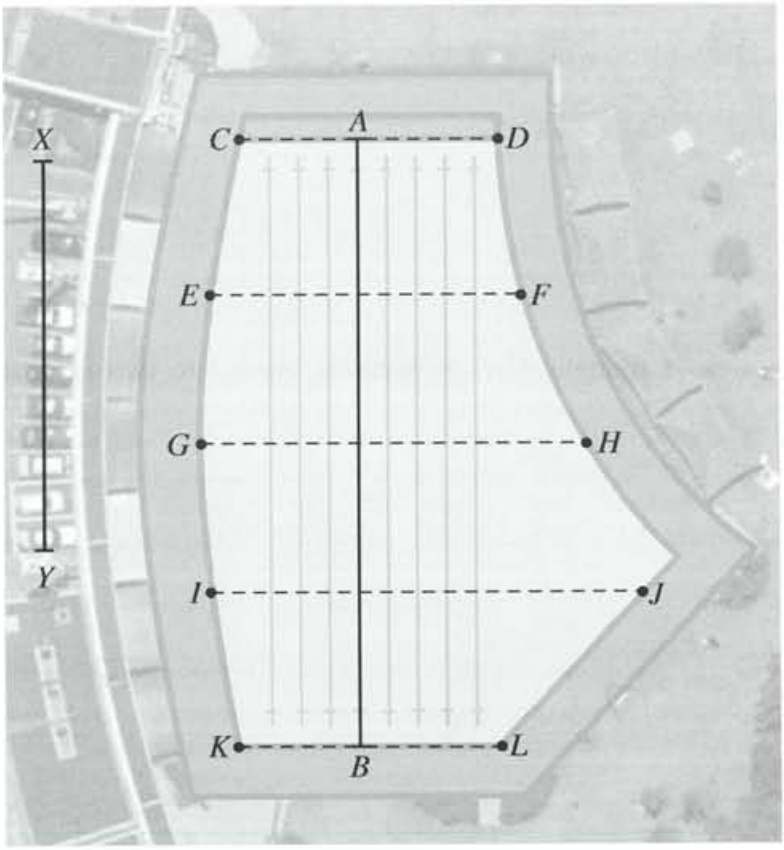

An aerial diagram of a swimming pool is shown.

The swimming pool is a standard length of 50 metres but is not in the shape of a rectangle.

(i) By measuring the length AB, determine the scale of the diagram. **1**

50m ÷ 8cm = 6.25 cm

1 cm = 6.25 m

(ii) Using this scale, calculate the length XY of the car park, in metres. **1**

5 × 6.25

∴ = 31.25m

Question 28 continues on page 25

Office Use Only – Do NOT write anything, or make any marks below this line.

Do NOT write in this area.

Question 28 (continued)

(iii) In the diagram of the swimming pool, the five widths are measured to be: **3**

$CD = 21.88$ m

$EF = 25.63$ m

$GH = 31.88$ m

$IJ = 36.25$ m

$KL = 21.88$ m

The average depth of the pool is 1.2 m.

Calculate the approximate volume of the swimming pool, in cubic metres. In your calculations, use TWO applications of Simpson's Rule.

$A = \frac{h}{3}(d_F + 4d_m + d_L)$

$A = \frac{50}{3}(21.88 + 4 \times 31.88 + 21.88)$

$\therefore A = 2854.66$

$V = AL$

$= 2854.66 \times 1.2$

$= 3425.6$

$\therefore V = 3425.6 m^3$

End of Question 28

Office Use Only – Do NOT write anything, or make any marks below this line.

Question 29 (15 marks)

(a) The cost of hiring an open space for a music festival is \$120 000. The cost will be shared equally by the people attending the festival, so that C (in dollars) is the cost per person when n people attend the festival.

(i) Complete the table below by filling in the THREE missing values. **1**

Number of people (n)	500	1000	1500	2000	2500	3000
Cost per person (C)	240	120	80	60	48	40

(ii)

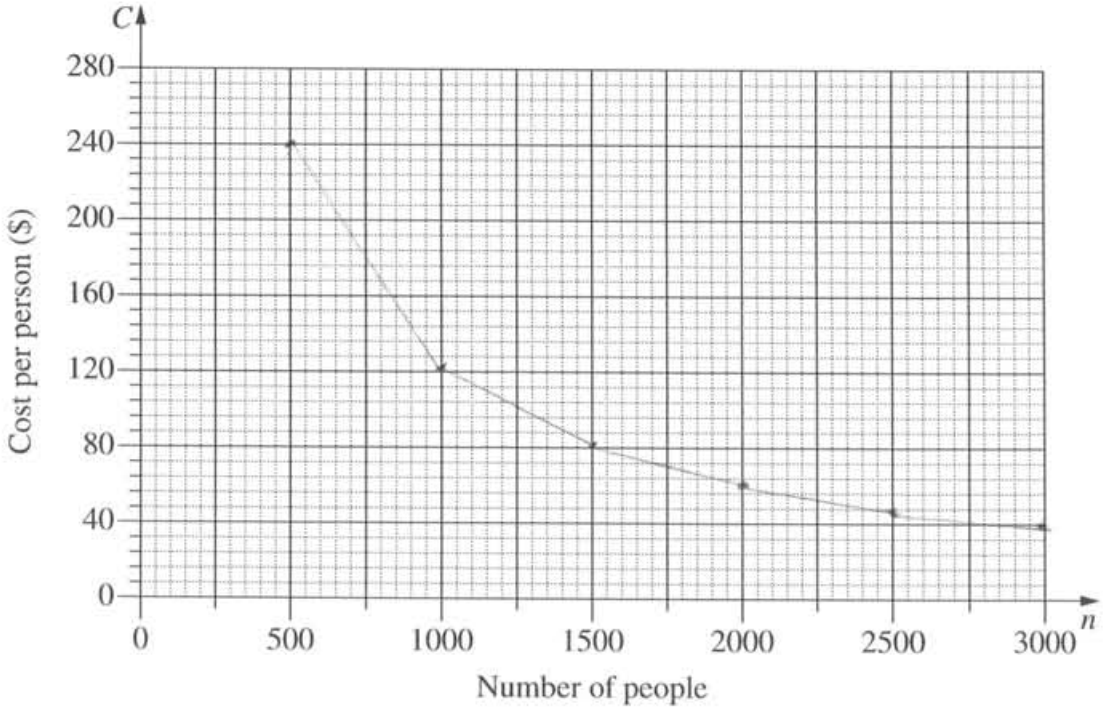

Using the values from the table, draw the graph showing the relationship between n and C. **2**

(iii) What equation represents the relationship between n and C? **1**

Number of people = cost per person

Question 29 continues on page 27

Office Use Only – Do NOT write anything, or make any marks below this line.

Do NOT write in this area.

Question 29 (continued)

(iv) Give ONE limitation of this equation in relation to this context. **1**

The number of people is limited to prevent tickets costing $0

(v) Is it possible for the cost per person to be $94? Support your answer with appropriate calculations. **1**

120000 ÷ 94 = 1276.60 people

therefore cost would not be equally distributed.

(b) What is the maximum number of standard drinks that a male weighing 84 kg can consume over 4 hours in order to maintain a blood alcohol content (BAC) of less than 0.05? **3**

$$BAC = \frac{10N - 7.5H}{6.8M}$$

$$= \frac{10N - 7.5 \times 4}{6.8 \times 84}$$

$$= \frac{10 \times 6 - 7.5 \times 4}{6.8 \times 84}$$

$$= 0.05$$

∴ 6 standard drinks

Question 29 continues on page 28

Office Use Only – Do NOT write anything, or make any marks below this line.

Question 29 (continued)

(c) Terry and Kim each sat twenty class tests. Terry's results on the tests are displayed in the box-and-whisker plot shown in part (i).

(i)

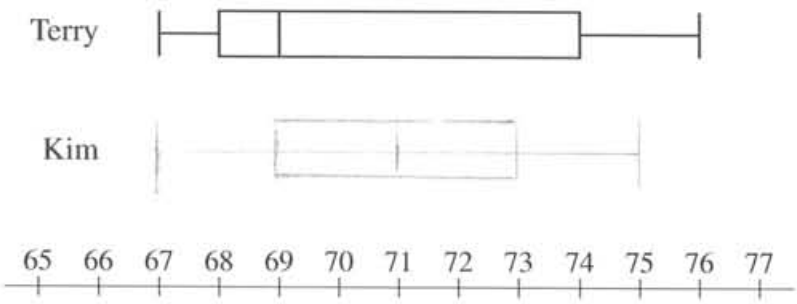

Kim's 5-number summary for the tests is 67, 69, 71, 73, 75. **1**

Draw a box-and-whisker plot to display Kim's results below that of Terry's results.

(ii) What percentage of Terry's results were below 69? **1**

2/9 2%

(iii) Terry claims that his results were better than Kim's. Is he correct? Justify your answer by referring to the summary statistics and the skewness of the distributions. **4**

Kim is below 69

Kim displays equal distribution wher as Terry displays negative distribution.

End of Question 29

Office Use Only – Do NOT write anything, or make any marks below this line.

DO NOT write in this area.

Question 30 (15 marks)

(a) Chandra and Sascha plan to have \$20 000 in an investment account in 15 years time for their grandchild's university fees. **3**

The interest rate for the investment account will be fixed at 3% per annum compounded monthly.

Calculate the amount that they will need to deposit into the account now in order to achieve their plan.

$PV = \frac{FV}{(1+r)^n}$ $\frac{20000}{(1+0.03)^{\frac{15}{12}}}$

$= 1927.45$

$\therefore$ \$1927.45 is needed

Question 30 continues on page 30

Office Use Only – Do NOT write anything, or make any marks below this line.

Question 30 (continued)

(b)

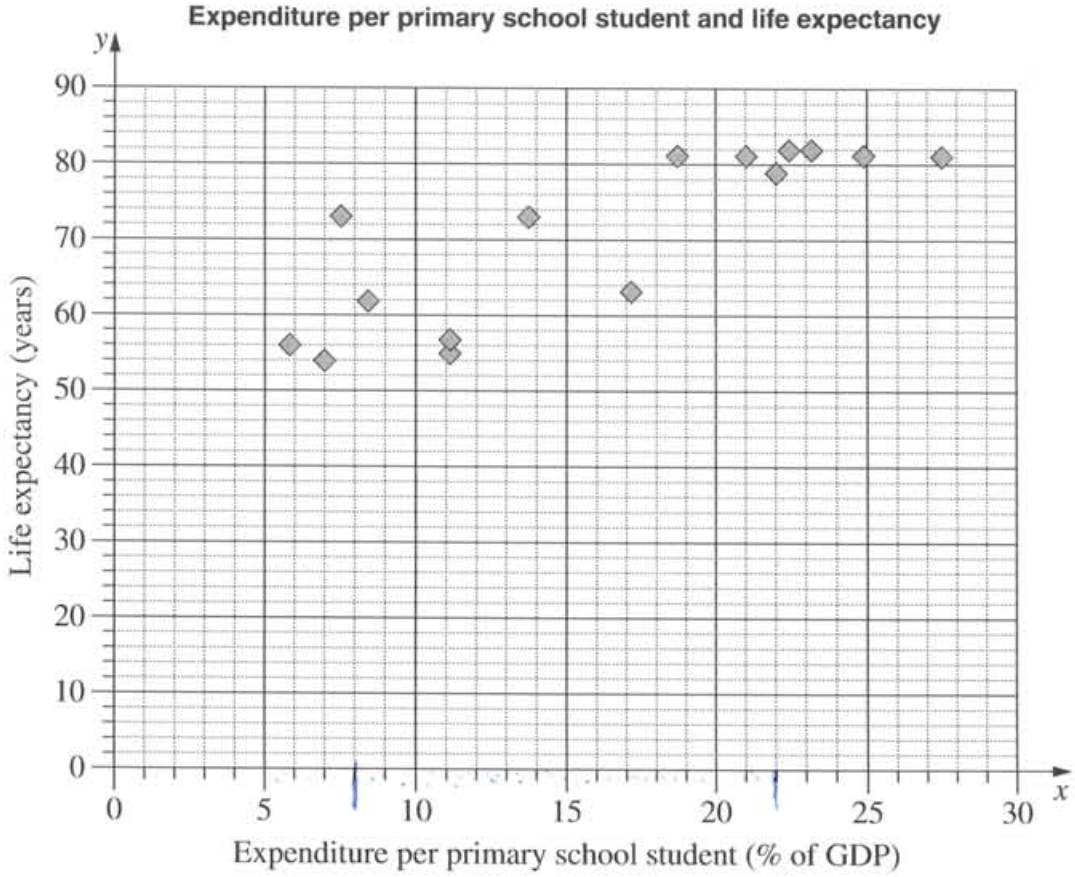

The scatterplot shows the relationship between expenditure per primary school student, as a percentage of a country's Gross Domestic Product (GDP), and the life expectancy in years for 15 countries.

(i) For the given data, the correlation coefficient, r, is 0.83. What does this indicate about the relationship between expenditure per primary school student and life expectancy for the 15 countries? **1**

negative showing a vast difference in amount spent

Question 30 continues on page 31

Office Use Only – Do NOT write anything, or make any marks below this line.

Do NOT write in this area.

Question 30 (continued)

(ii) For the data representing expenditure per primary school student, Q_L is 8.4 and Q_U is 22.5. **1**

What is the interquartile range?

IQR=15

(iii) Another country has an expenditure per primary school student of 47.6% of its GDP. Would this country be an outlier for this set of data? Justify your answer with calculations. **2**

yes as graph depicts between 5 - 30%

(iv) The expenditures per primary school student for the 15 countries in the scatterplot are: **2**

5.9, 7, 7.6, 8.4, 11.2, 11.2, 13.7, 17.1, 18.7, 21.1, 22, 22.5, 23.2, 24.9, 27.6

Complete the table below by calculating the mean, $\bar{x}$, and the standard deviation, σ_x, of these data. Calculate both values to two decimal places.

The table also shows the mean, $\bar{y}$, and the standard deviation, σ_y, of life expectancy for the same 15 countries.

	Mean	*Standard deviation*
Expenditure per primary school student	$\bar{x}$ = 17.1	σ_x =
Life expectancy	$\bar{y} = 70.73$	$\sigma_y = 10.94$

Question 30 continues on page 32

Office Use Only – Do NOT write anything, or make any marks below this line.

Question 30 (continued)

(v) Using the values from the table in part (iv), show that the equation of the least-squares line of best fit is **2**

$$y = 1.29x + 49.9.$$

.....

.....

.....

.....

.....

.....

.....

.....

(vi) On the scatterplot on page 30, draw the least-squares line of best fit, $y = 1.29x + 49.9$. **2**

(vii) Using this line, or otherwise, estimate the life expectancy in a country which has an expenditure per primary school student of 18% of its GDP. **1**

.....

.....

(viii) Why is this line NOT useful for predicting life expectancy in a country which has expenditure per primary school student of 60% of its GDP? **1**

.....

.....

.....

.....

.....

.....

End of paper

Office Use Only – Do NOT write anything, or make any marks below this line.

DO NOT write in this area.

Section II extra writing space

If you use this space, clearly indicate which question you are answering.

Office Use Only – Do NOT write anything, or make any marks below this line.

Section II extra writing space

If you use this space, clearly indicate which question you are answering.

DO NOT write in this area.

Office Use Only – Do NOT write anything, or make any marks below this line.

BLANK PAGE

Office Use Only – Do NOT write anything, or make any marks below this line.

BLANK PAGE

DO NOT WRITE IN THIS AREA.

© 2014 Board of Studies, Teaching and Educational Standards NSW

Office Use Only – Do NOT write anything, or make any marks below this line.